Name:_____ Period:_____ Date:_____

Chemistry Laboratory Equipment

Complete the following data sheet using the equipment at your station. There is no right or wrong answer, just use your powers of reasoning and deduction. Write in pencil so that you can make corrections during the group discussion.

OBJECT	NAME	USE	NOTES
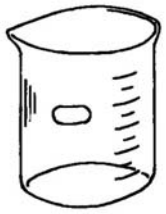			
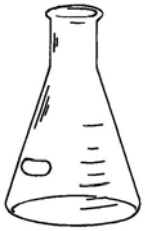			
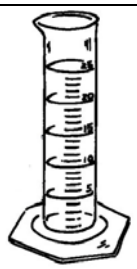			
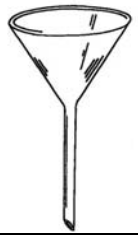			
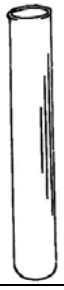			

Name:_____ Period:_____ Date:_____

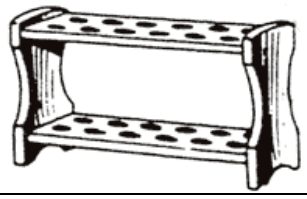			
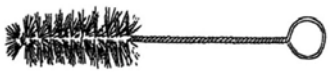			
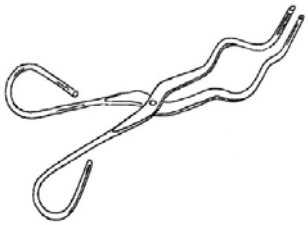			
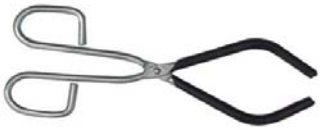			
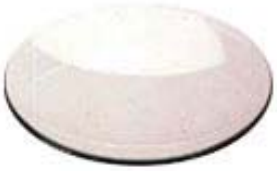			
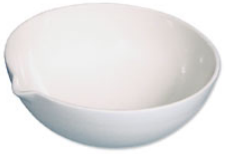			
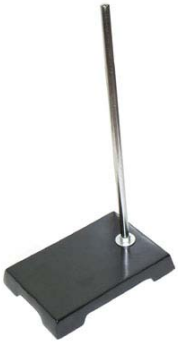			
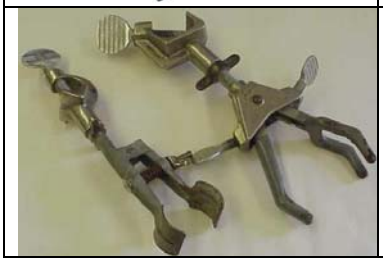			

Name:_____ Period:_____ Date:_____

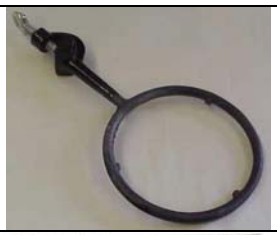			
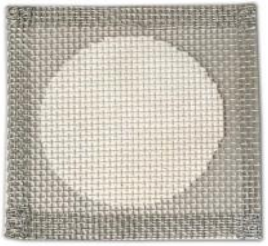			
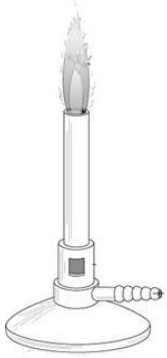			
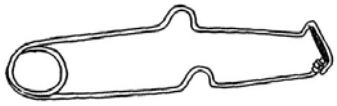			
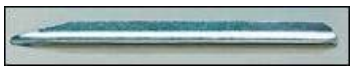			
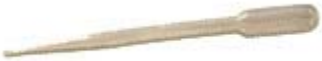			
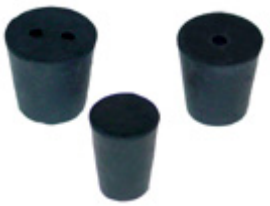			
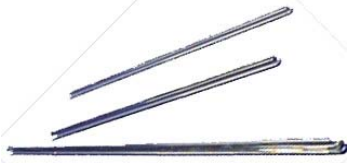			