Chemistry Laboratory Equipment

Complete the following data sheet using the equipment at your station. There is no right or wrong answer, just use your powers of reasoning and deduction. Write in pencil so that you can make corrections during the group discussion.

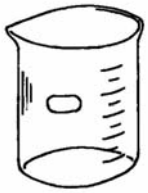

Name:_____

Use: _____

_____

_____

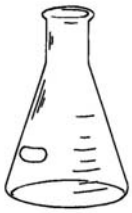

Name:_____

Use: _____

_____

_____

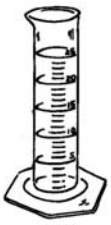

Name:_____

Use: _____

_____

_____

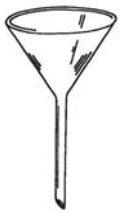

Name:_____

Use: _____

_____

_____

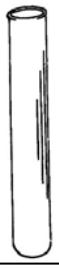

Name:_____

Use: _____

_____

_____

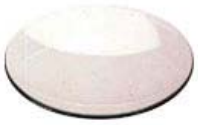

Name:_____

Use: _____

_____

_____

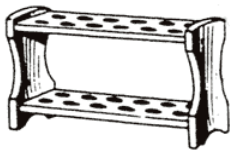

Name:_____

Use: _____

_____

_____

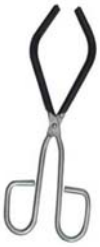

Name:_____

Use: _____

_____

_____

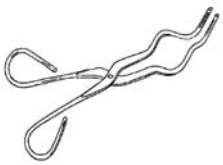

Name:_____

Use: _____

_____

_____

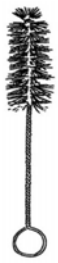

Name:_____

Use: _____

_____

_____

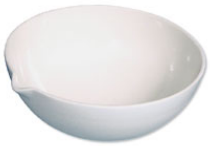

Name:_____

Use: _____

_____

_____

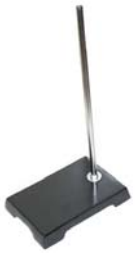

Name:_____

Use: _____

_____

_____

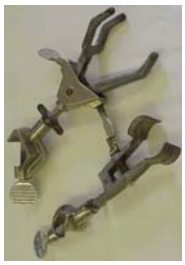

Name:_____

Use: _____

_____

_____

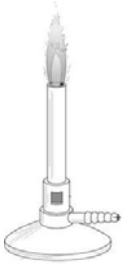

Name:_____

Use: _____

_____

_____

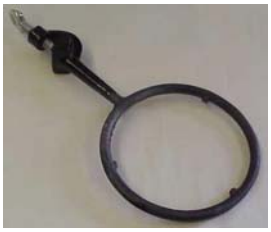

Name:_____

Use: _____

_____

_____

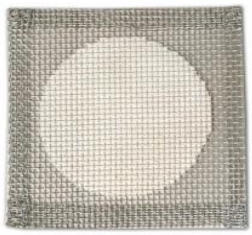

Name:_____

Use: _____

_____

_____

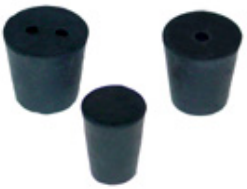

Name:_____

Use: _____

_____

_____

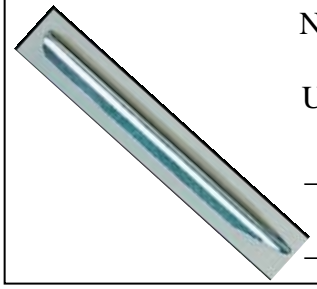

Name:_____

Use: _____

_____

_____

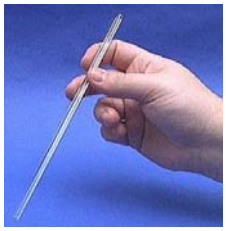

Name:_____

Use: _____

_____

_____

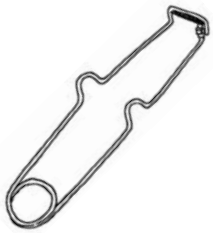

Name:_____

Use: _____

_____

_____

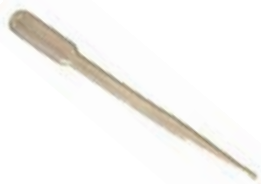

Name:_____

Use: _____

_____

_____

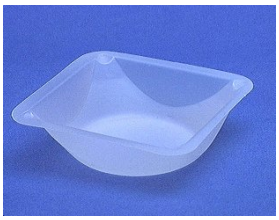

Name:_____

Use: _____

_____

_____